Warmup

Solve the following using substitution

$x+y = -3$

$y = \boxed{x+3}$

$x+x+3=-3$

$2x+\cancel{3}=-3$

$-\cancel{3} \quad -3$

$\frac{\cancel{2}x}{\cancel{2}} = \frac{-6}{2}$

$x=-3$

$y=-3+3$

$y=0$

$(-3,0)$

Solve the following using elimination

A test has 20 questions worth 100 points. There are True/False questions worth 3 points each and multiplie choice worth 11 points each. How many of each kind of question are on the test?

$x=$ T/F

$y=$ MC

$(x+y=20)$

$3x+11y=100$

$-3x-3y=-60$

$8y=40$

$\frac{8y}{8} = \frac{40}{8}$

$y=5$ MC ques

$x+\cancel{5}=20$

$-\cancel{5} \quad -5$

$x=15$ T/F ques

Systems of Equations Word Problems

Period____

1) Find the value of two numbers if their sum is 12 and their difference is 4.

x = 1st #
y = 2nd #

$x + \cancel{y} = 12$
$x - \cancel{y} = 4$
$2x = 16$

$\frac{2x}{2} = \frac{16}{2}$ $x = 8$

$8 + y = 12$
$-8 \quad -8$
$y = 4$

2) The difference of two numbers is 3. Their sum is 13. Find the numbers.

3) Flying to Kampala with a tailwind a plane averaged 158 km/h. On the return trip the plane only averaged 112 km/h while flying back into the same wind. Find the speed of the wind and the speed of the plane in still air.

x = speed of plane
y = speed of wind

$x + \cancel{y} = 158$
$x - \cancel{y} = 112$
$\frac{2x}{2} = \frac{270}{2}$

x = 135 km/h Plane speed

$135 + y = 158$
$-135 \quad -135$
y = 23 km/h wind speed

4) The school that Stefan goes to is selling tickets to a choral performance. On the first day of ticket sales the school sold 3 senior citizen tickets and 1 child ticket for a total of $38. The school took in $52 on the second day by selling 3 senior citizen tickets and 2 child tickets. Find the price of a senior citizen ticket and the price of a child ticket.

x = senior ticket
y = child ticket

$-1(3x + 1y = 38)$
$3x + 2y = 52$

$-3x - 1y = -38$
$3x + 2y = 52$
$1y = 14$ Child ticket

$3x + 1(14) = 38$
$3x + 14 = 38$
$-14 \quad -14$
$\frac{3x}{3} = \frac{24}{3}$ x = $8 senior

5) The sum of the digits of a certain two-digit number is 7. Reversing its digits increases the number by 9. What is the number?

add = 7

x1 + 6	−16	↔	61
x2 + 5	25		52
3 + 4	34	+9	43
0 + 7			

34

6) A boat traveled 210 miles downstream and back. The trip downstream took 10 hours. The trip back took 70 hours. What is the speed of the boat in still water? What is the speed of the current?

speed downstream $\frac{210 \text{ miles}}{10 \text{ hr}}$ = 21 mph

speed upstream $\frac{210 \text{ miles}}{70 \text{ hr}}$ = 3 mph

x = speed boat
y = speed current

$x + \cancel{y} = 21$
$+ \; x - \cancel{y} = 3$
$\frac{2x}{2} = \frac{24}{2}$

x = 12 mph speed of boat

$12 + y = 21$
$-12 \quad -12$
y = 9 mph speed of current

7) The state fair is a popular field trip destination. This year the senior class at High School A and the senior class at High School B both planned trips there. The senior class at High School A rented and filled 8 vans and 8 buses with 240 students. High School B rented and filled 4 vans and 1 bus with 54 students. Every van had the same number of students in it as did the buses. Find the number of students in each van and in each bus.

8) The senior classes at High School A and High School B planned separate trips to New York City. The senior class at High School A rented and filled 1 van and 6 buses with 372 students. High School B rented and filled 4 vans and 12 buses with 780 students. Each van and each bus carried the same number of students. How many students can a van carry? How many students can a bus carry?

9) Brenda's school is selling tickets to a spring musical. On the first day of ticket sales the school sold 3 senior citizen tickets and 9 child tickets for a total of $75. The school took in $67 on the second day by selling 8 senior citizen tickets and 5 child tickets. What is the price each of one senior citizen ticket and one child ticket?

10) Matt and Ming are selling fruit for a school fundraiser. Customers can buy small boxes of oranges and large boxes of oranges. Matt sold 3 small boxes of oranges and 14 large boxes of oranges for a total of $203. Ming sold 11 small boxes of oranges and 11 large boxes of oranges for a total of $220. Find the cost each of one small box of oranges and one large box of oranges.

11) A boat traveled 336 miles downstream and back. The trip downstream took 12 hours. The trip back took 14 hours. What is the speed of the boat in still water? What is the speed of the current?